© Educational Extensions

1.7 THE ATOM

1. Examine the atom models in the table below and fill in the required information.

Picture of Model	Scientist and Model Name	Model Characteristics
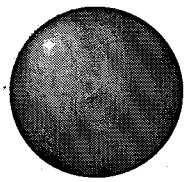		
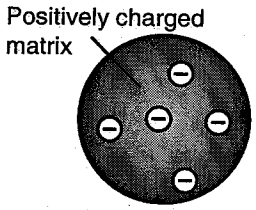		
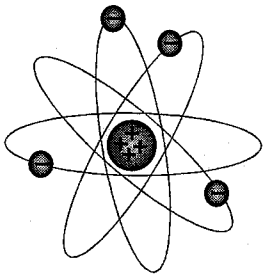		
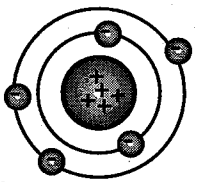		
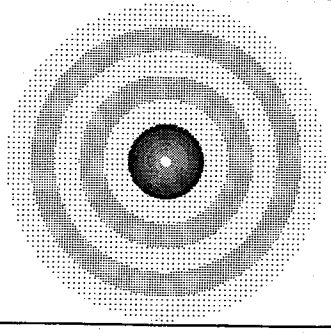		